CRACKER MATH !

Using Christie's Cheese Nips

Perimeter=___units Area=___square units

Perimeter=___ units Area=___ square units

Perimeter=___ units Area= ___ square units

Perimeter=

_____ units

Area=_____
square
units

Perimeter= _____ units Area= _____ square units